SUPERSTAR WORKSHEETS

Subtraction

NAME:

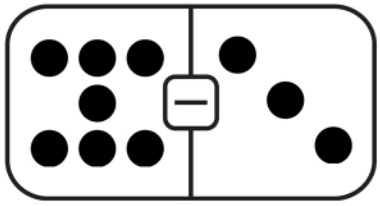

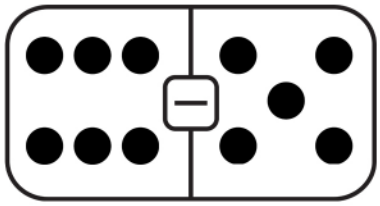

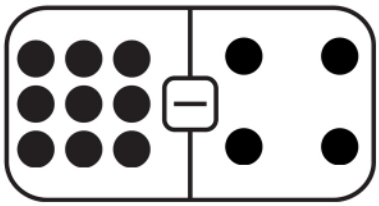

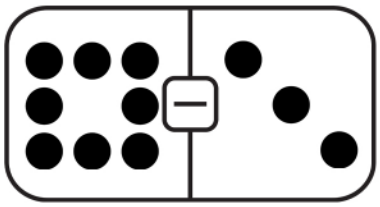

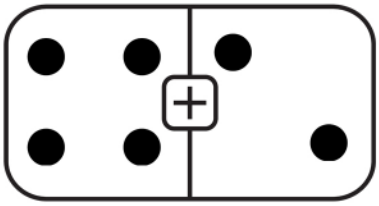

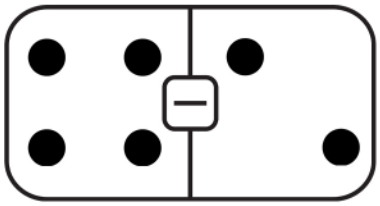

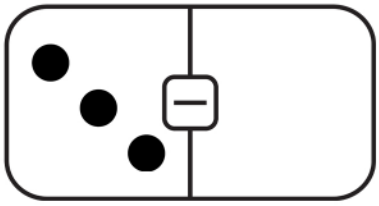

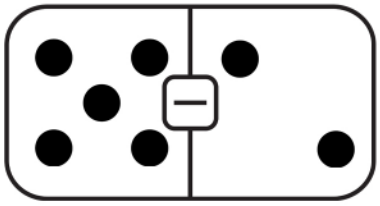

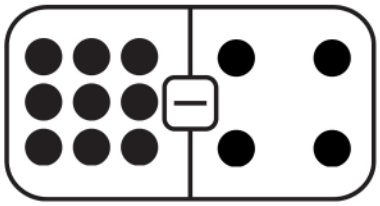

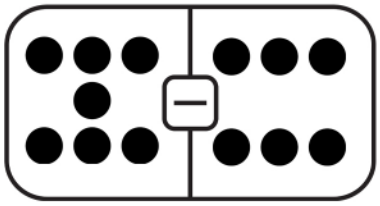

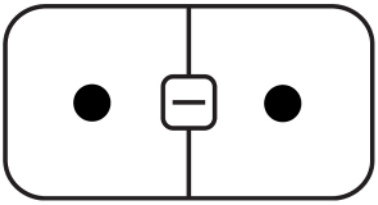

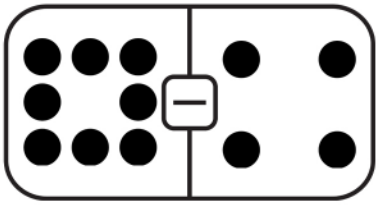

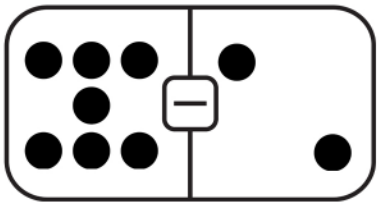

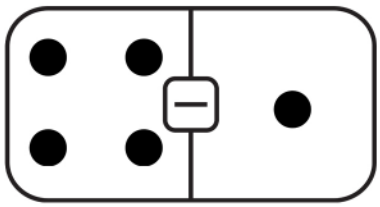