SUPERSTAR WORKSHEETS

Counting Object Groups Then Adding

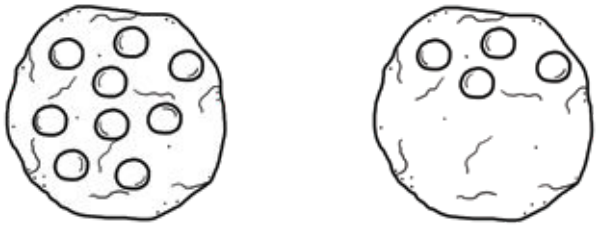

_____ and _____

equals _____ chips.

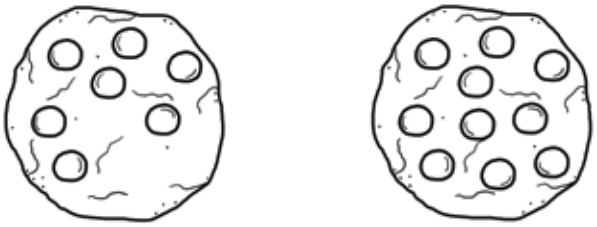

_____ and _____

equals _____ chips.

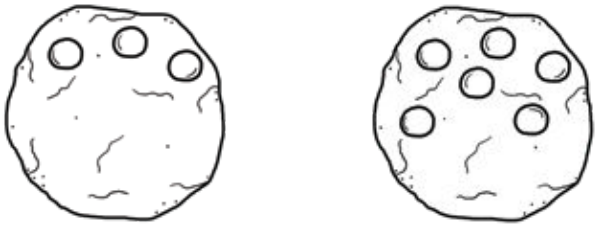

_____ and _____

equals _____ chips.

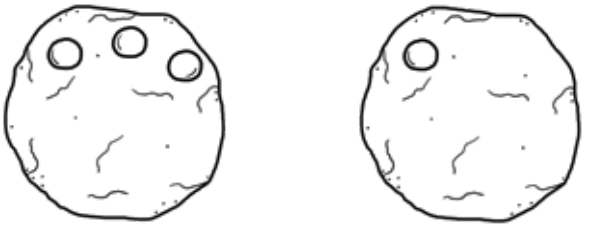

_____ and _____

equals _____ chips.

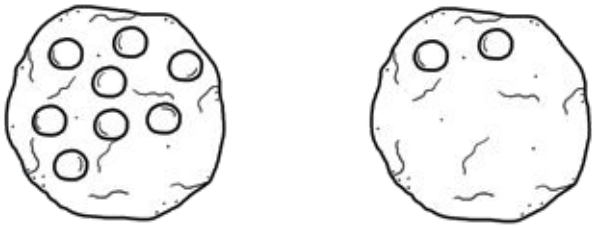

_____ and _____

equals _____ chips.

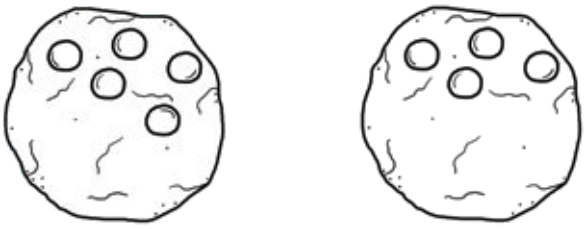

_____ and _____

equals _____ chips.

Images (c) Color Ideas Clipart