SUPERSTAR WORKSHEETS

Counting Fingers then Adding

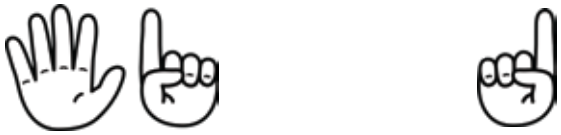

_____ and _____

equals _____ chips.

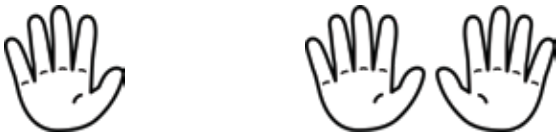

_____ and _____

equals _____ chips.

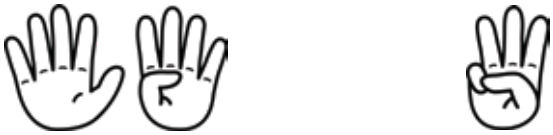

_____ and _____

equals _____ chips.

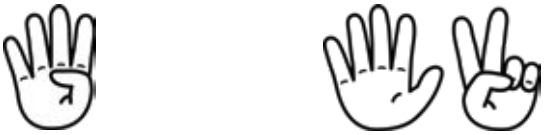

_____ and _____

equals _____ chips.

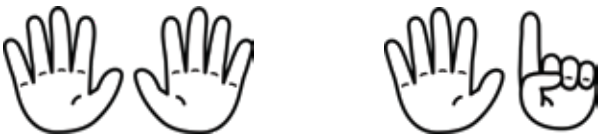

_____ and _____

equals _____ chips.

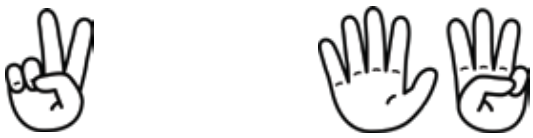

_____ and _____

equals _____ chips.

Images (c) Bunny on a Cloud