SUPERSTAR WORKSHEETS

Counting Object Groups then Subtracting

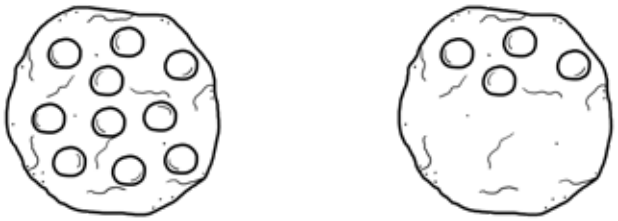

_____ minus _____

equals _____ chips.

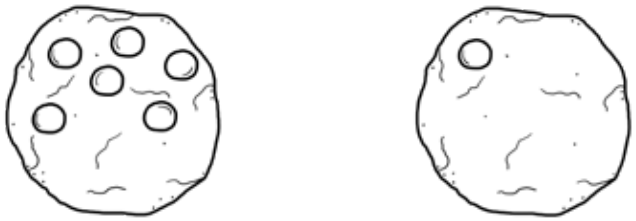

_____ minus _____

equals _____ chips.

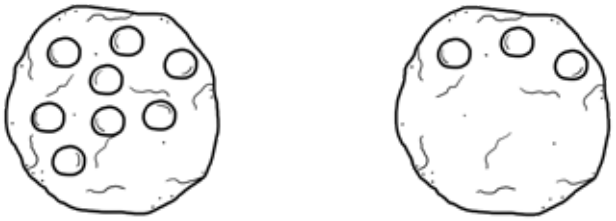

_____ minus _____

equals _____ chips.

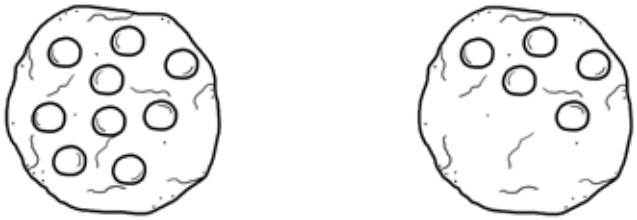

_____ minus _____

equals _____ chips.

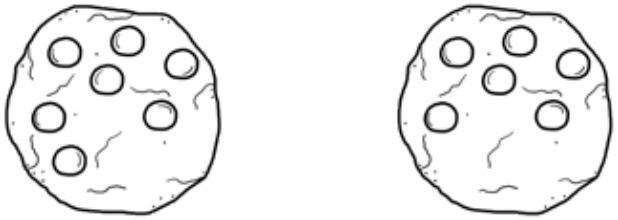

_____ minus _____

equals _____ chips.

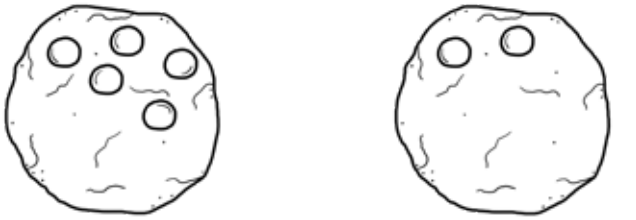

_____ minus _____

equals _____ chips.

Images © Color Ideas Clipart