SUPERSTAR WORKSHEETS

Counting Practice

Count the items and circle the correct number.

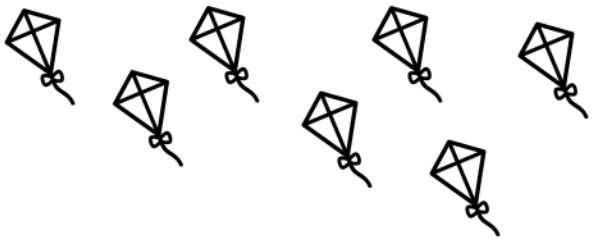

9 7 6

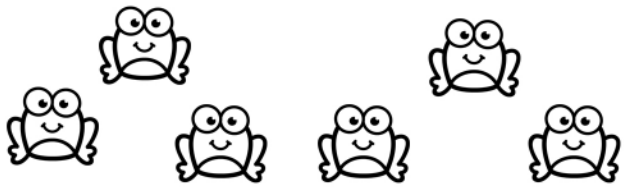

6 8 10

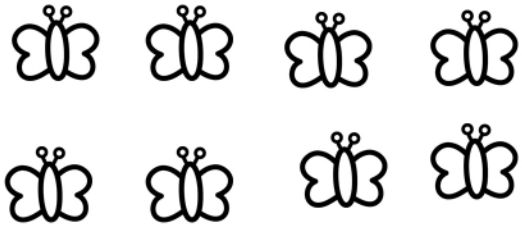

7 6 8

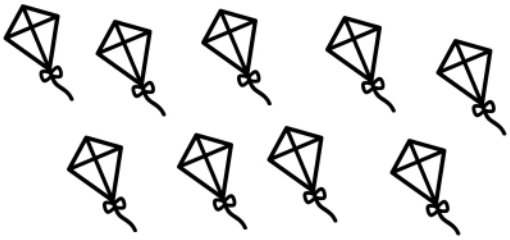

8 9 10

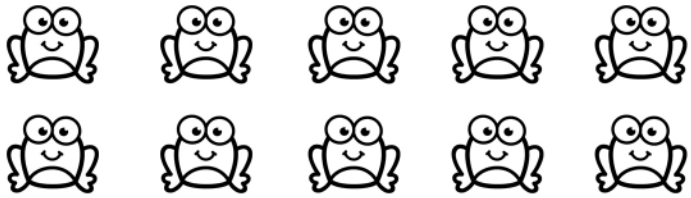

10 7 8

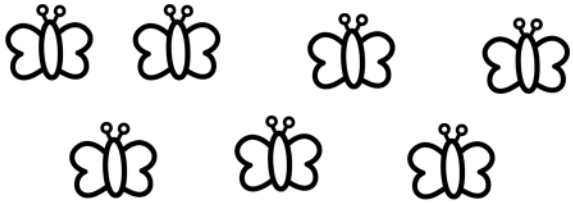

9 7 6

Images (c) Rainbow Sprinkles Studio