SUPERSTAR WORKSHEETS

Counting Practice

Count the items and circle the correct number.

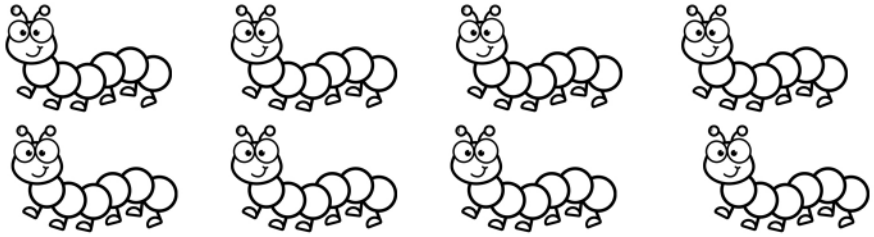

9 6 8

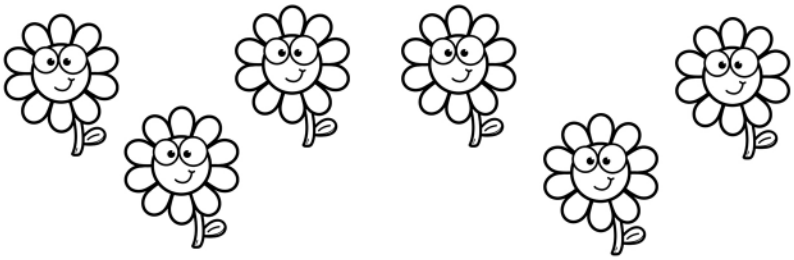

9 7 6

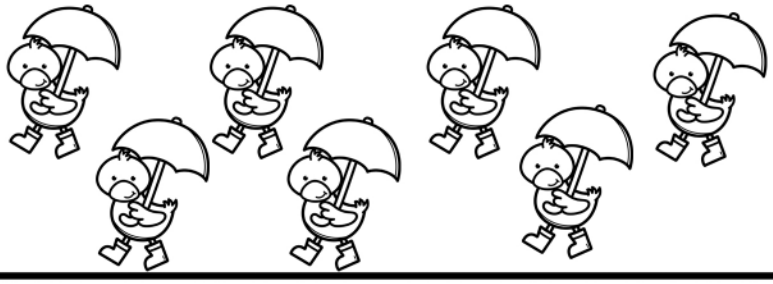

7 6 9

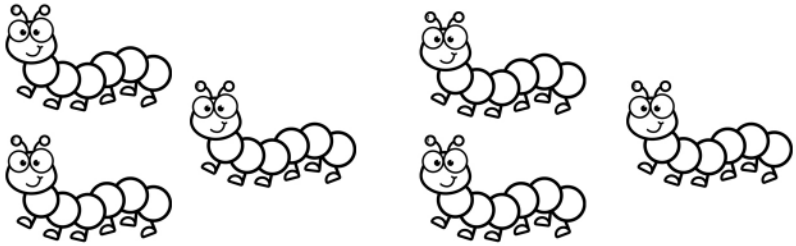

10 6 8

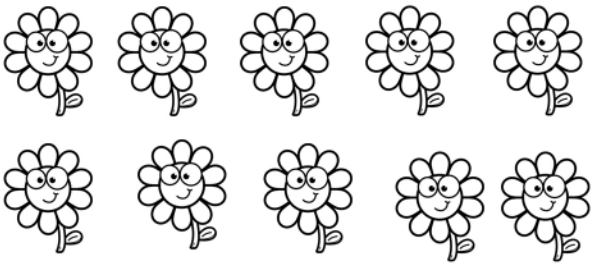

6 10 8

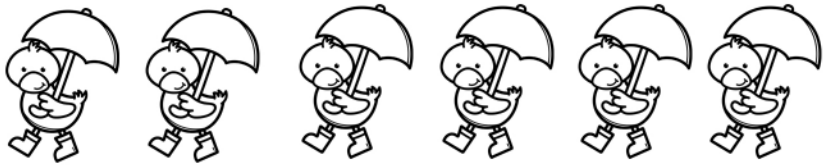

6 9 7

Images (c) Rainbow Sprinkles Studio