SUPERSTAR WORKSHEETS

Subtraction from 10

Write the equation the picture represents.

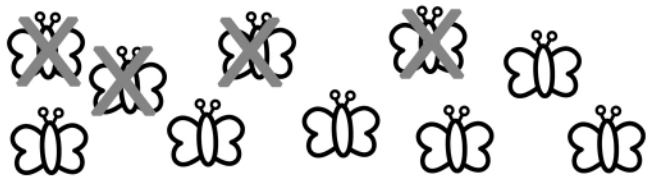

___ - ___ = ___

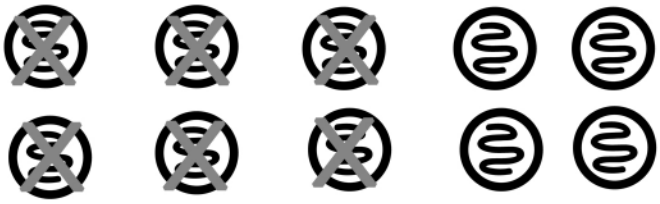

___ - ___ = ___

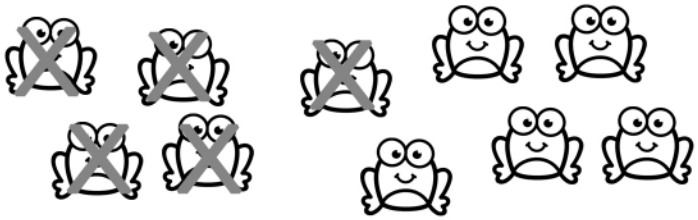

___ - ___ = ___

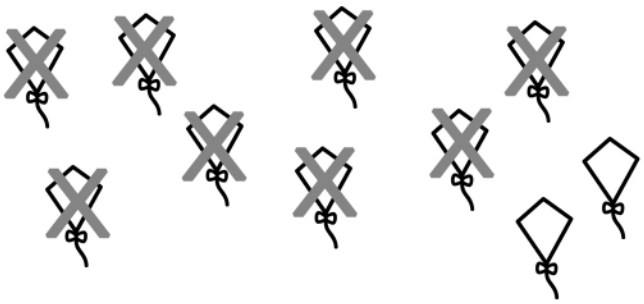

___ - ___ = ___

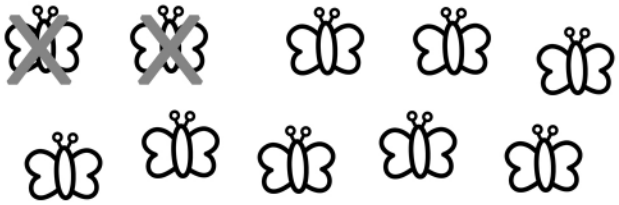

___ - ___ = ___

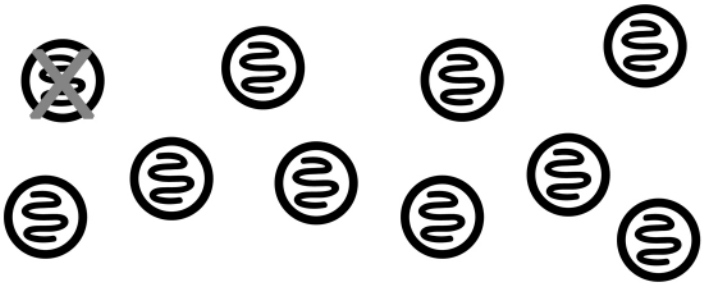

___ - ___ = ___

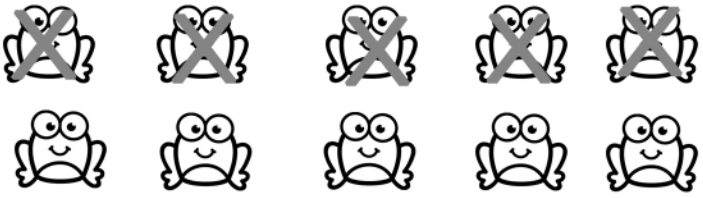

___ - ___ = ___

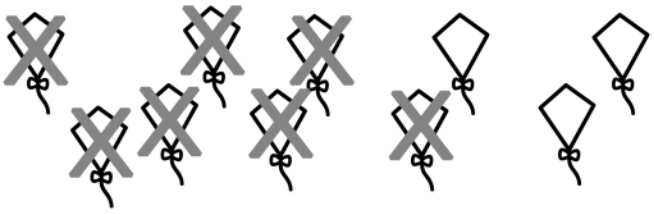

___ - ___ = ___

Images (c) Rainbow Sprinkle Studio