SUPERSTAR WORKSHEETS

Even or Odd

Name:

Date:

Count the objects. Write the number then write if it's odd or even.

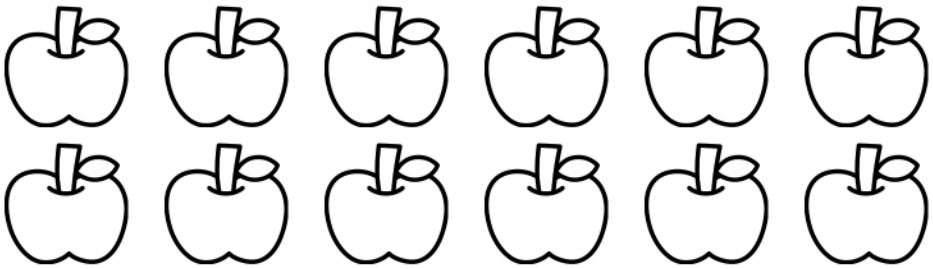

How many apples? _____

Odd or even? _____

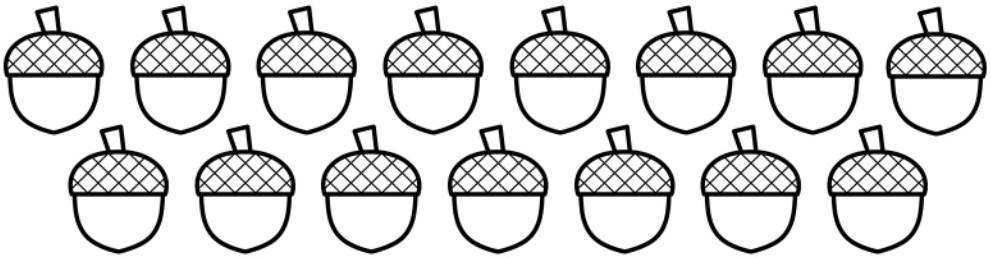

How many acorns? _____

Odd or even? _____

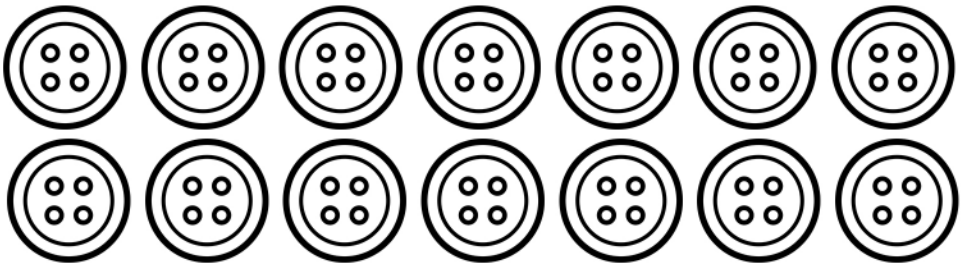

How many buttons? _____

Odd or even? _____

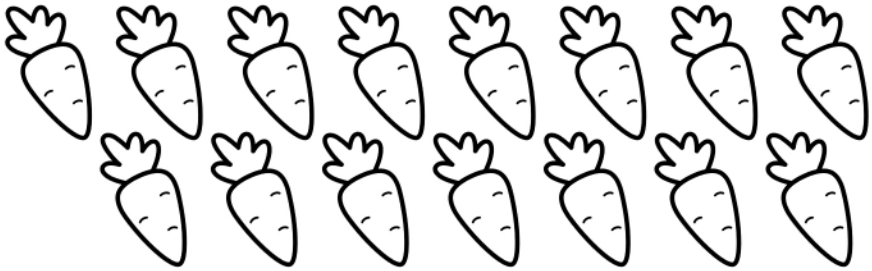

How many carrots? _____

Odd or even? _____

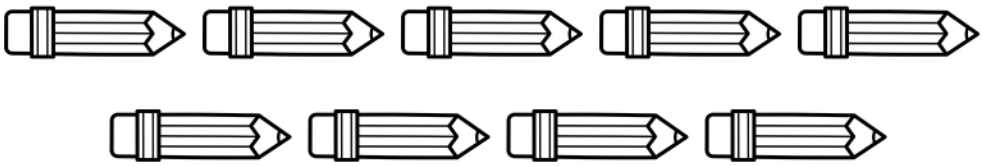

How many pencils? _____

Odd or even? _____

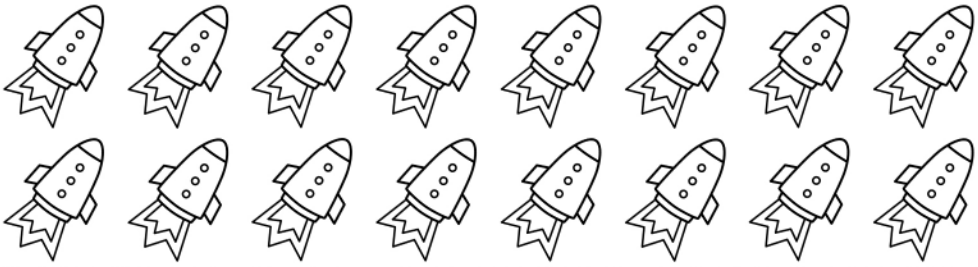

How many rockets? _____

Odd or even? _____

Images (c) Bunny on a Cloud