SUPERSTAR WORKSHEETS

Backward Elapsed Time

Name:

Date:

Find the elapsed time for each problem.

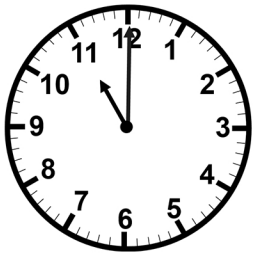

TO

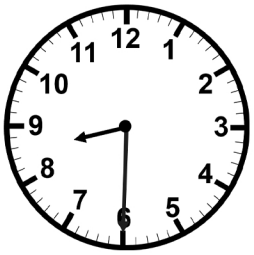

_____ HOURS

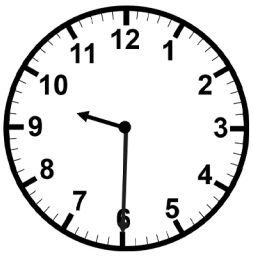

TO

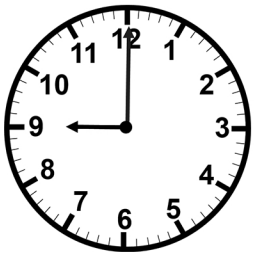

_____ HOURS

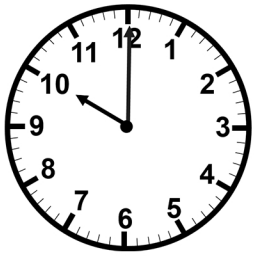

TO

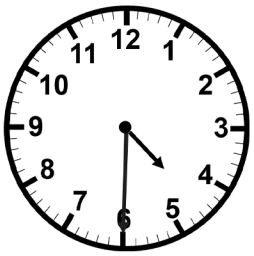

_____ HOURS

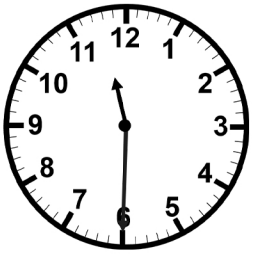

TO

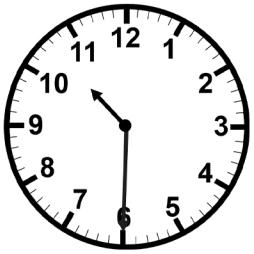

_____ HOURS

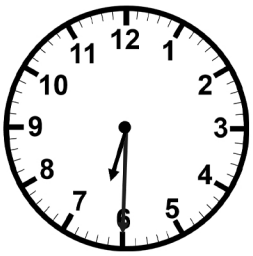

TO

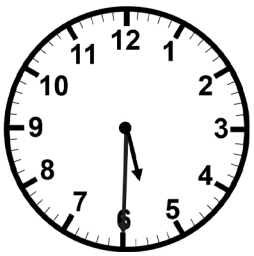

_____ HOURS

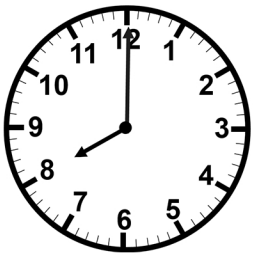

TO

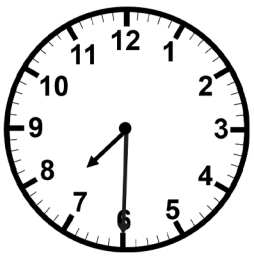

_____ HOURS

Images (c) Forever Learning and Growing