SUPERSTAR WORKSHEETS

Backward Elapsed Time

Name:

Date:

Find the elapsed time for each problem.

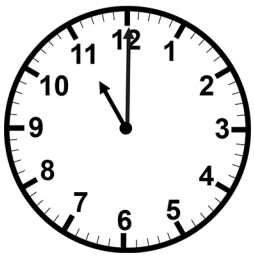
TO
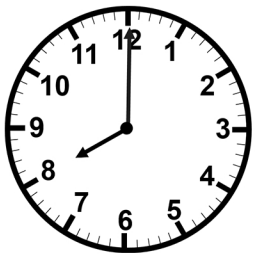
_____ HOURS

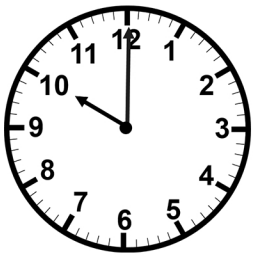
TO
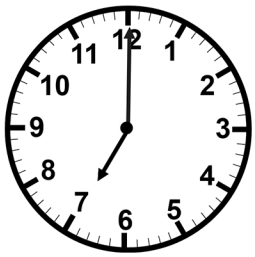
_____ HOURS

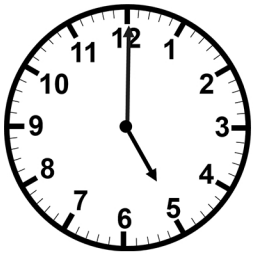
TO
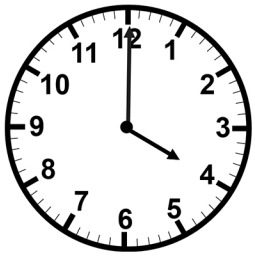
_____ HOURS

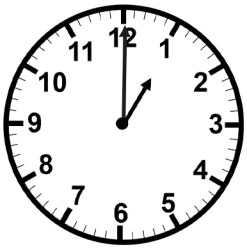
TO
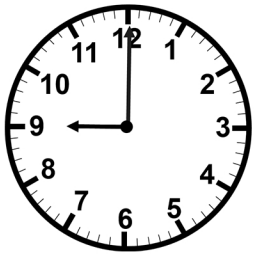
_____ HOURS

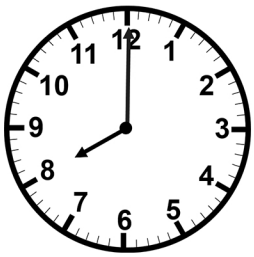
TO
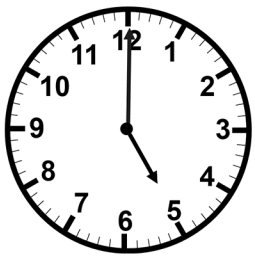
_____ HOURS

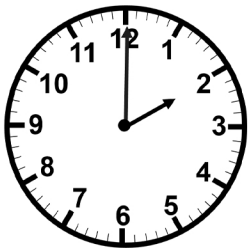
TO
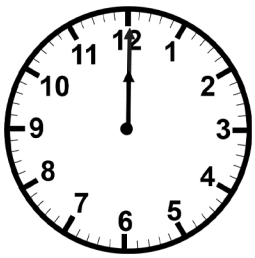
_____ HOURS

Images (c) Forever Learning and Growing