Number Lines

Name:

Integers 0-10

Identify and label where each set of points should be placed on the number lines below.

1.

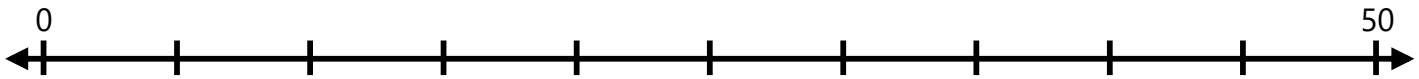

28, 18

2.

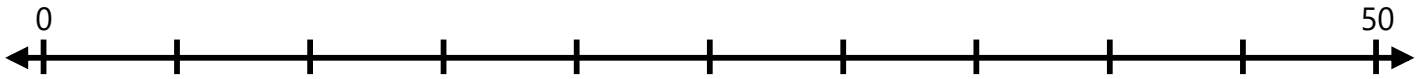

48, 47

3.

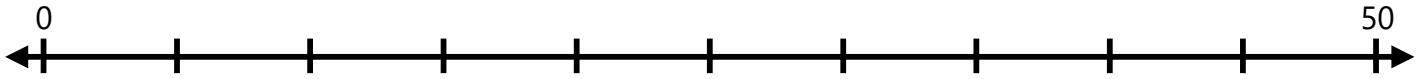

11, 46

4.

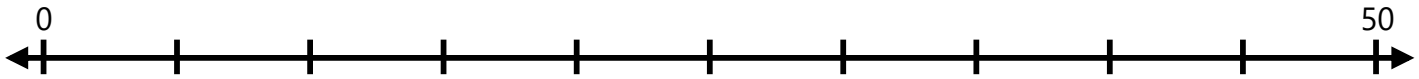

24, 3

5.

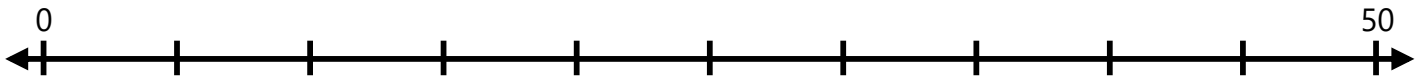

25, 21

6.

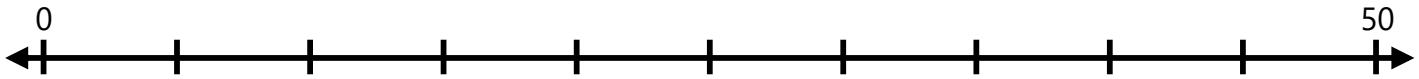

39, 31

Number Lines

Name:

Integers 0-10

Identify and label where each set of points should be placed on the number lines below.

1.

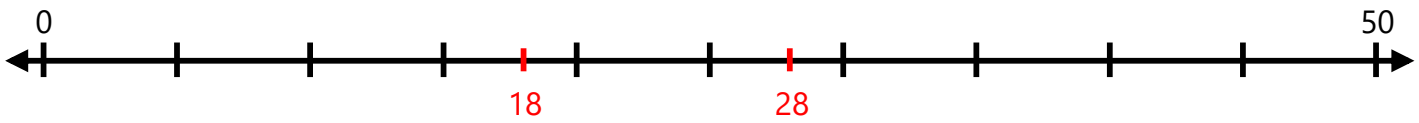

28, 18

2.

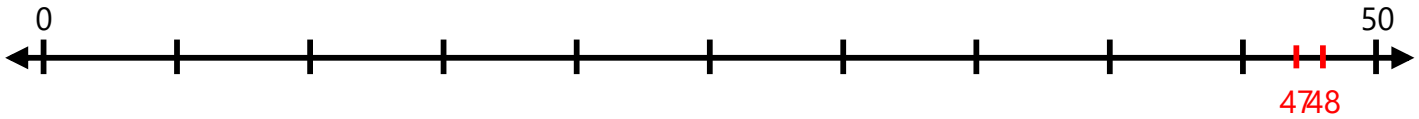

48, 47

3.

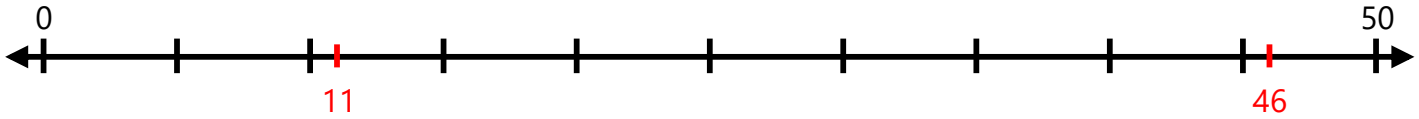

11, 46

4.

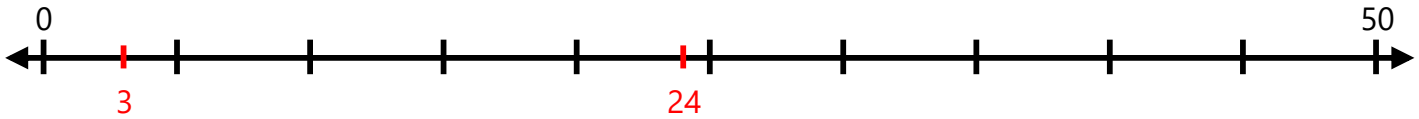

24, 3

5.

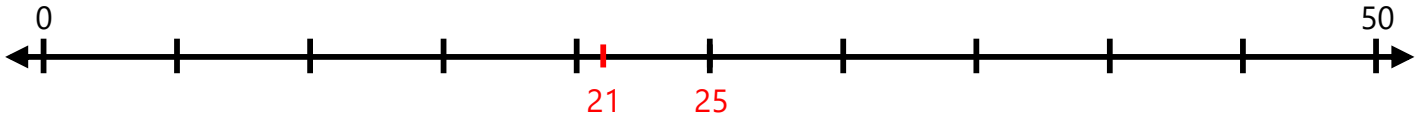

25, 21

6.

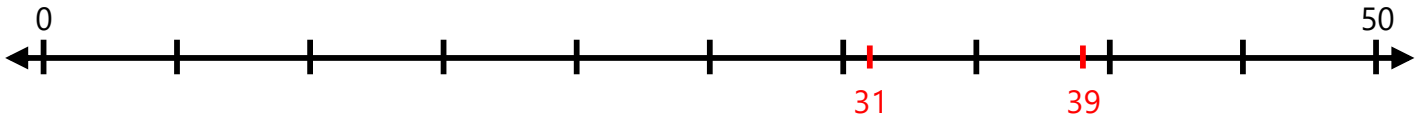

39, 31