SUPERSTAR WORKSHEETS

Roll, Slide, Stack

Name:

Date:

Indicate whether each shape has the ability to roll, slide, and/or stack by placing an X in the corresponding box.

Shape	Name	Roll	Slide	Stack
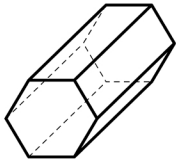	Hexagonal Prism			
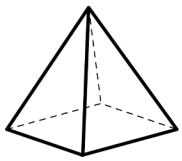	Pyramid			
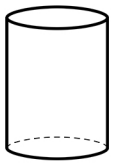	Cylinder			
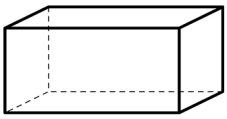	Cuboid			
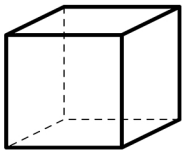	Cube			
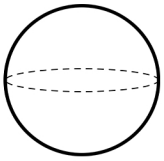	Sphere			
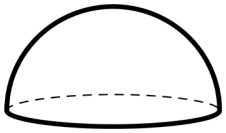	Hemisphere			
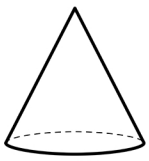	Cone			
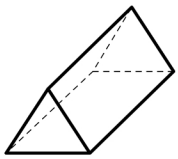	Triangular Prism			

Images (c) Bunny on a Cloud, Zip-A-Dee-Doo-Dah