SUPERSTAR WORKSHEETS

Ordinal Numbers

Name:

Date:

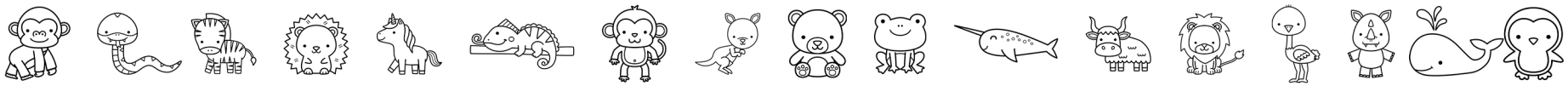

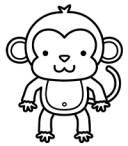

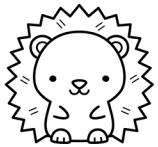

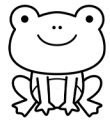

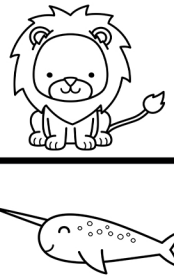

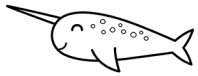

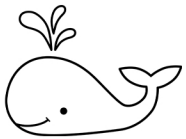

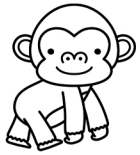

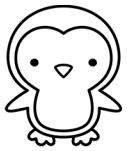

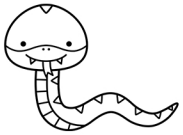

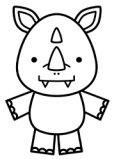

Write the order each animal is in. Use the key bank at the bottom as needed.

first	second	third	fourth	fifth	sixth	seventh	eighth	ninth	tenth
eleventh	twelfth	thirteenth	fourteenth	fifteenth	sixteenth	seventeenth	eighteenth	nineteenth	twenty

Images (c) Bunny on a Cloud