SUPERSTAR WORKSHEETS

Ordinal Numbers

Name:

Date:

Draw a line from the object to the ordinal number.

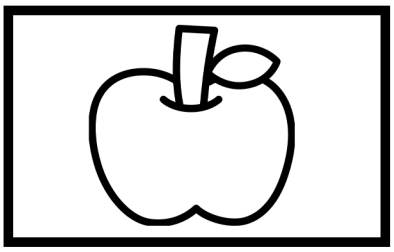

third

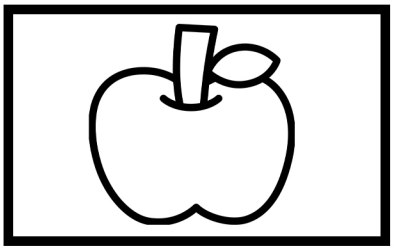

sixth

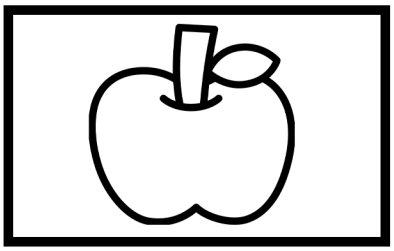

first

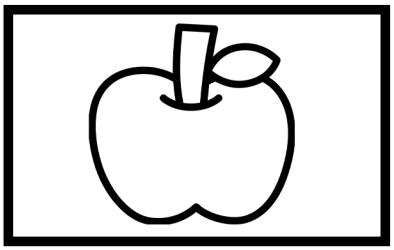

fourth

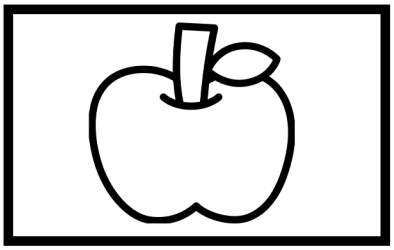

second

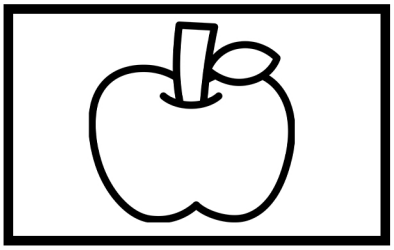

fifth

Images (c)