SUPERSTAR WORKSHEETS

Silly Gnomes Counting

Name:

Date:

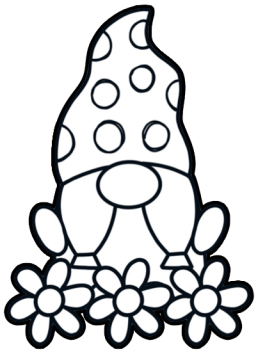

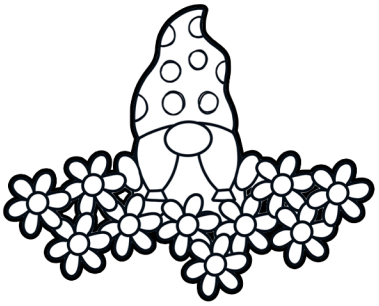

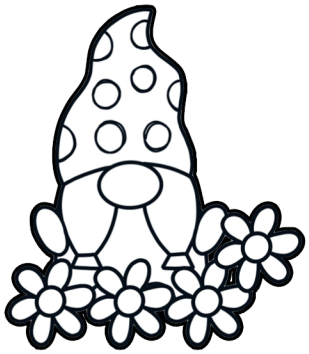

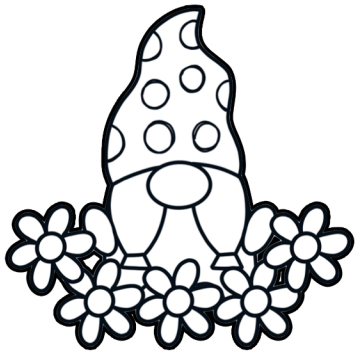

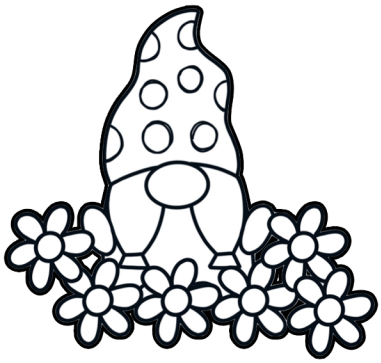

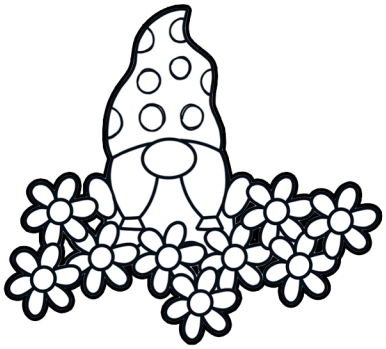

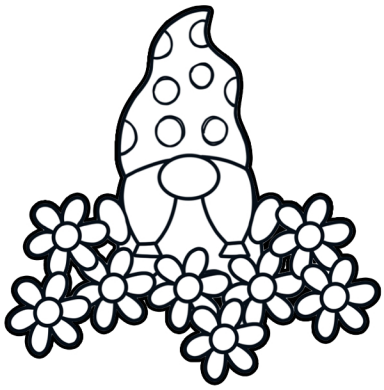

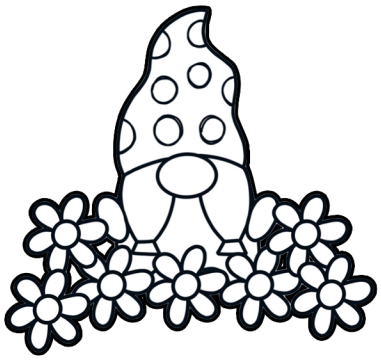

Count the flowers on each gnome and write the number on the line.

Images (c) PH Clips Trioriginals