SUPERSTAR WORKSHEETS

Groundhog Counting

Name:

Date:

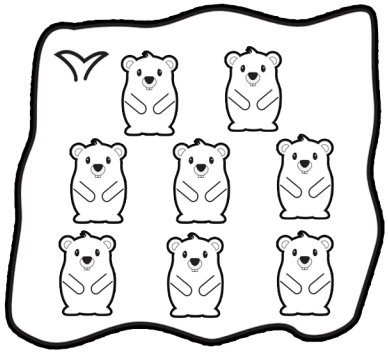

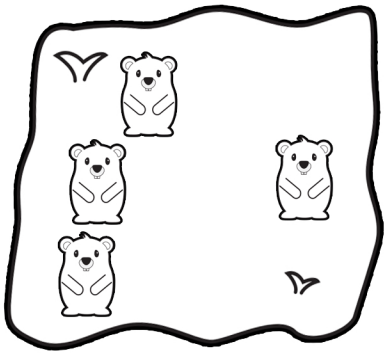

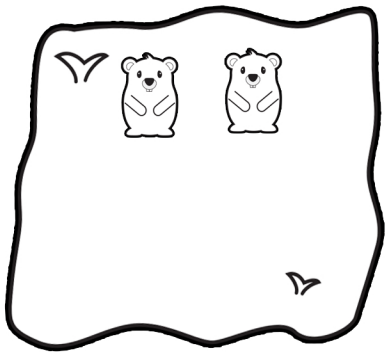

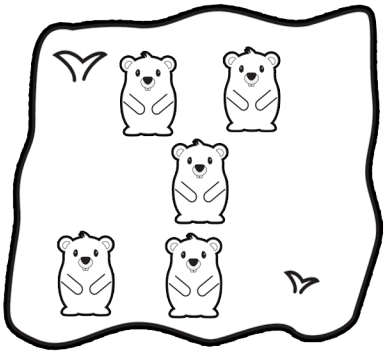

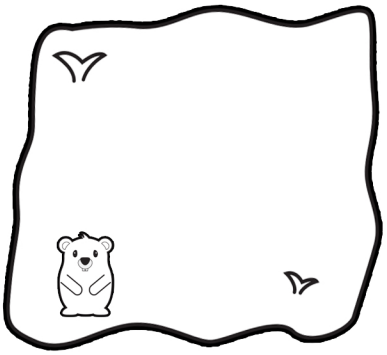

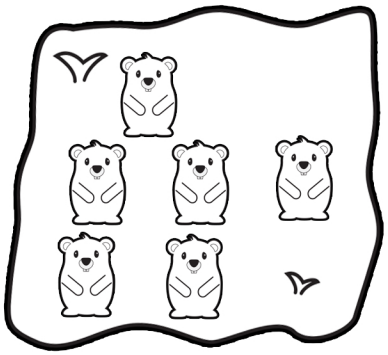

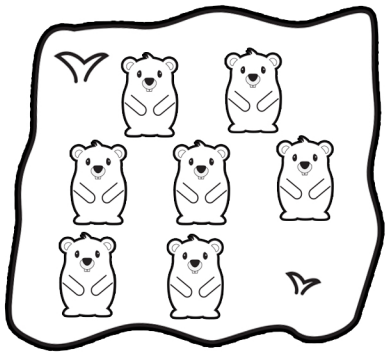

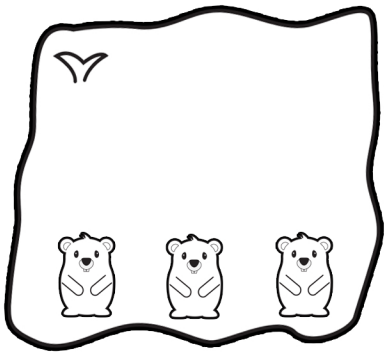

Count the groundhogs on each grass and write the number on the line.

Images (c) Mandy Moose Designs