SUPERSTAR WORKSHEETS

Winter
Make 10

Name:

Date:

Color in the empty boxes with color. Write the total number of colored boxes on the line to complete the problem.

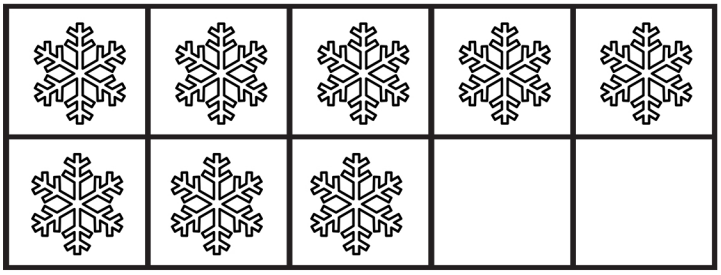

8 + _____ = 10

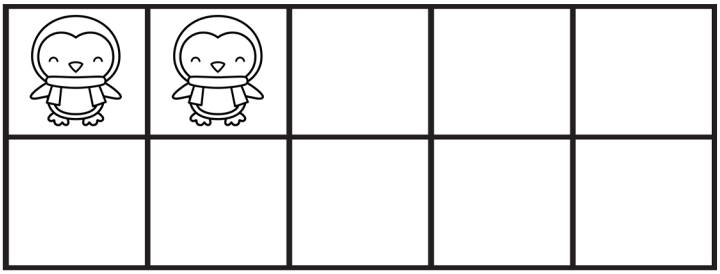

2 + _____ = 10

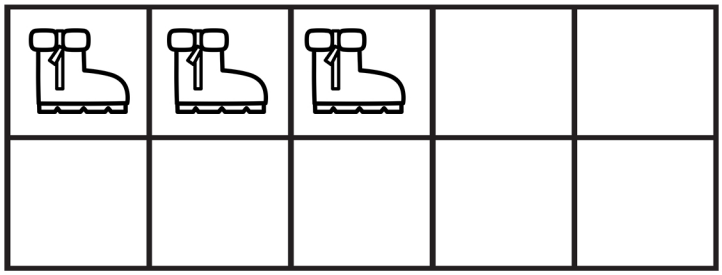

3 + _____ = 10

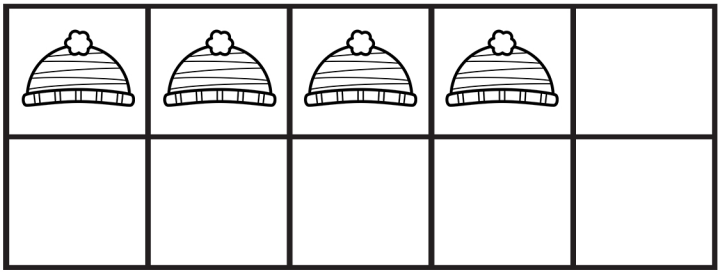

4 + _____ = 10

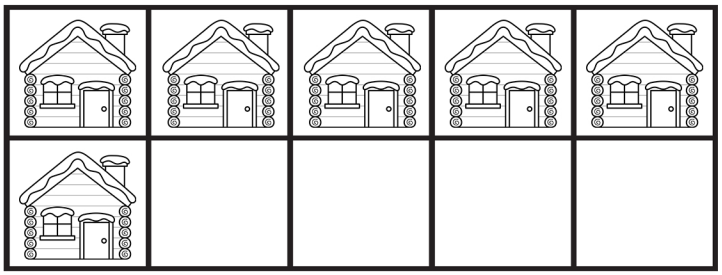

6 + _____ = 10

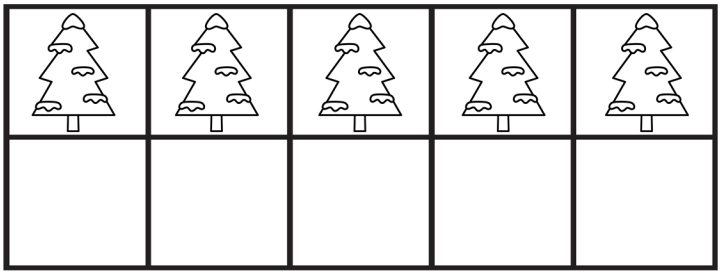

5 + _____ = 10

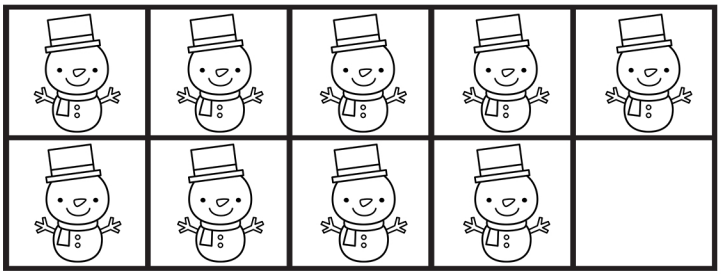

9 + _____ = 10

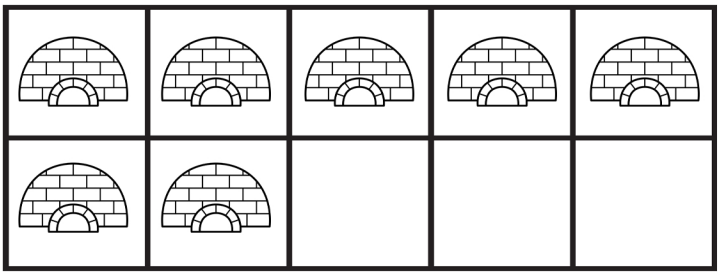

7 + = 10

Images (c) Educlips